KHỞI ĐỘNG

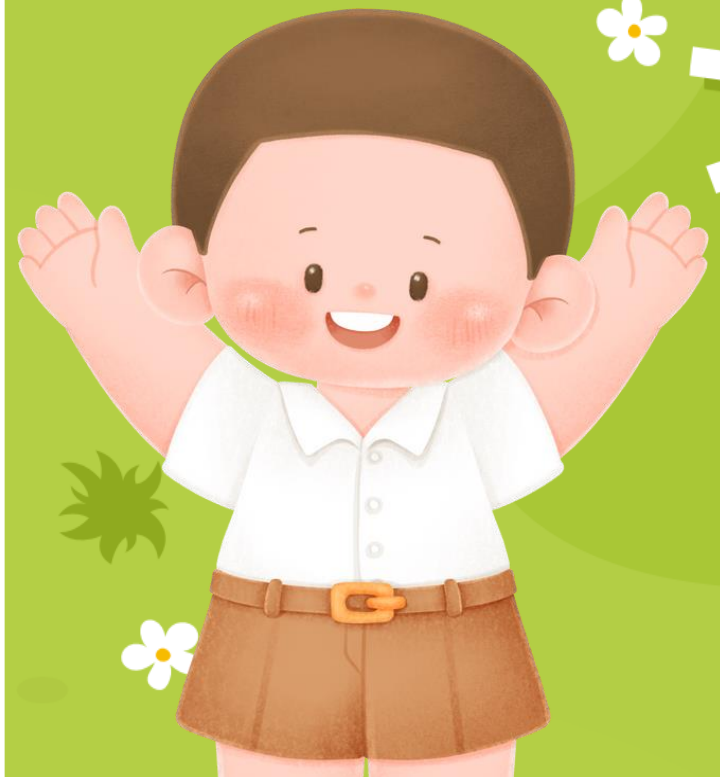

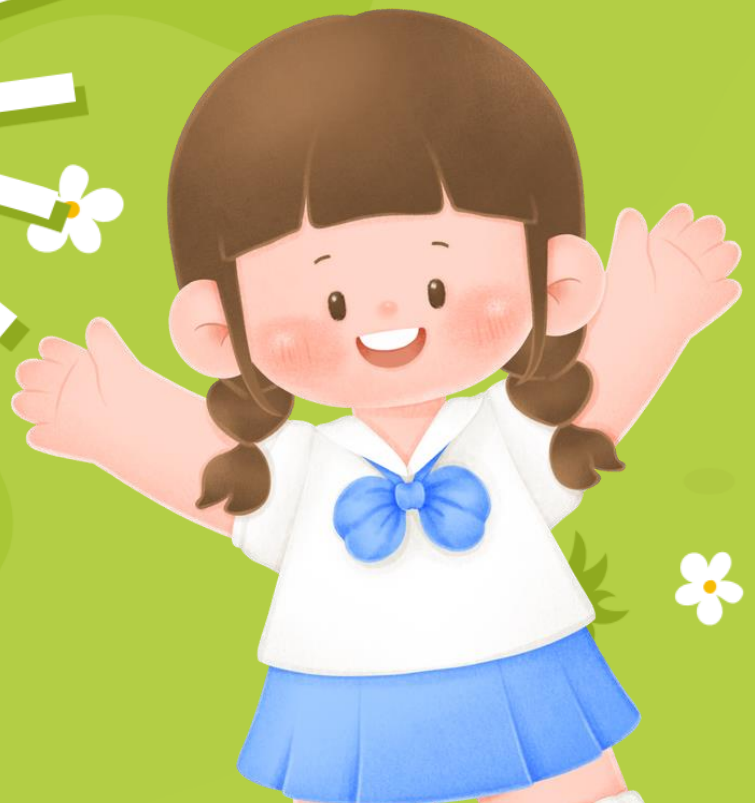

ĂN KHẾ TRẢ VÀNG

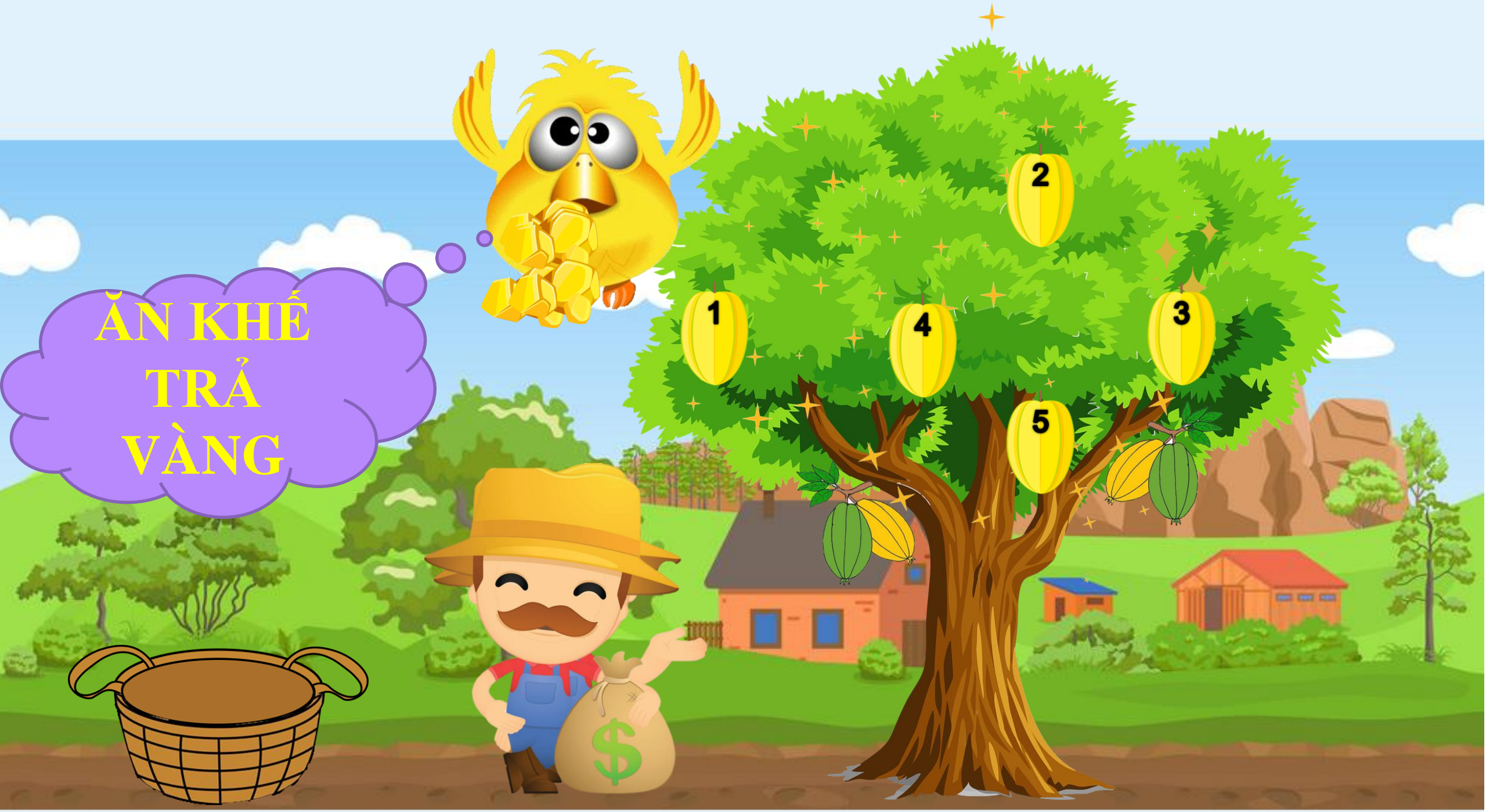

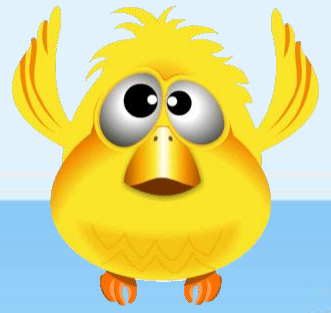

$$1 + 5 = ?$$

6

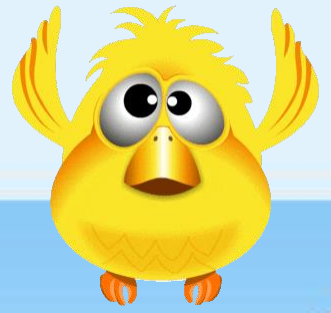

$$2 + 3 = ?$$

5

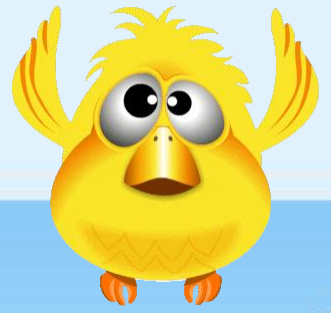

$$1 + 6 = ?$$

7

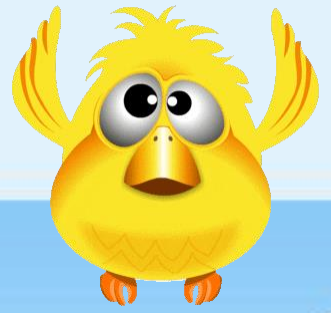

$$2 + 6 = ?$$

8

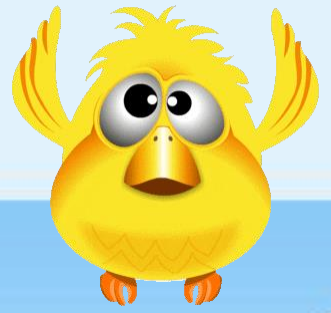

$$1 + 2 = ?$$

$$3$$

BÀI 10

PHÉP CỘNG TRONG PHẠM VI 10

(Tiết 3)

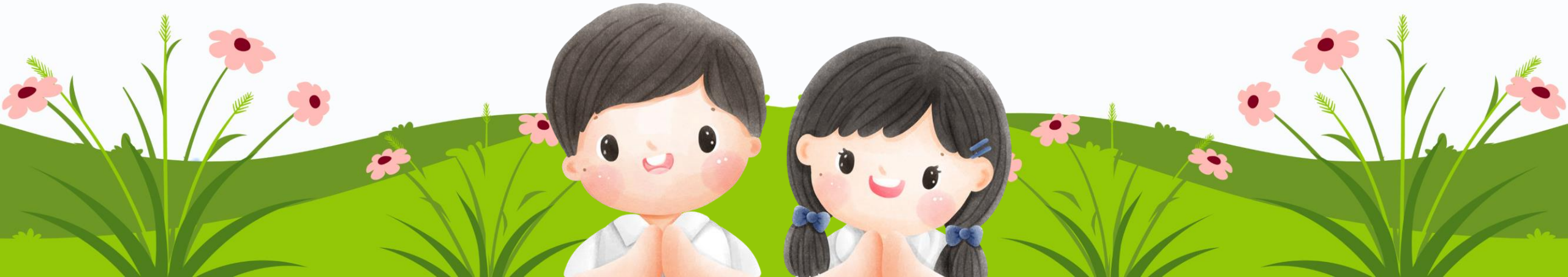

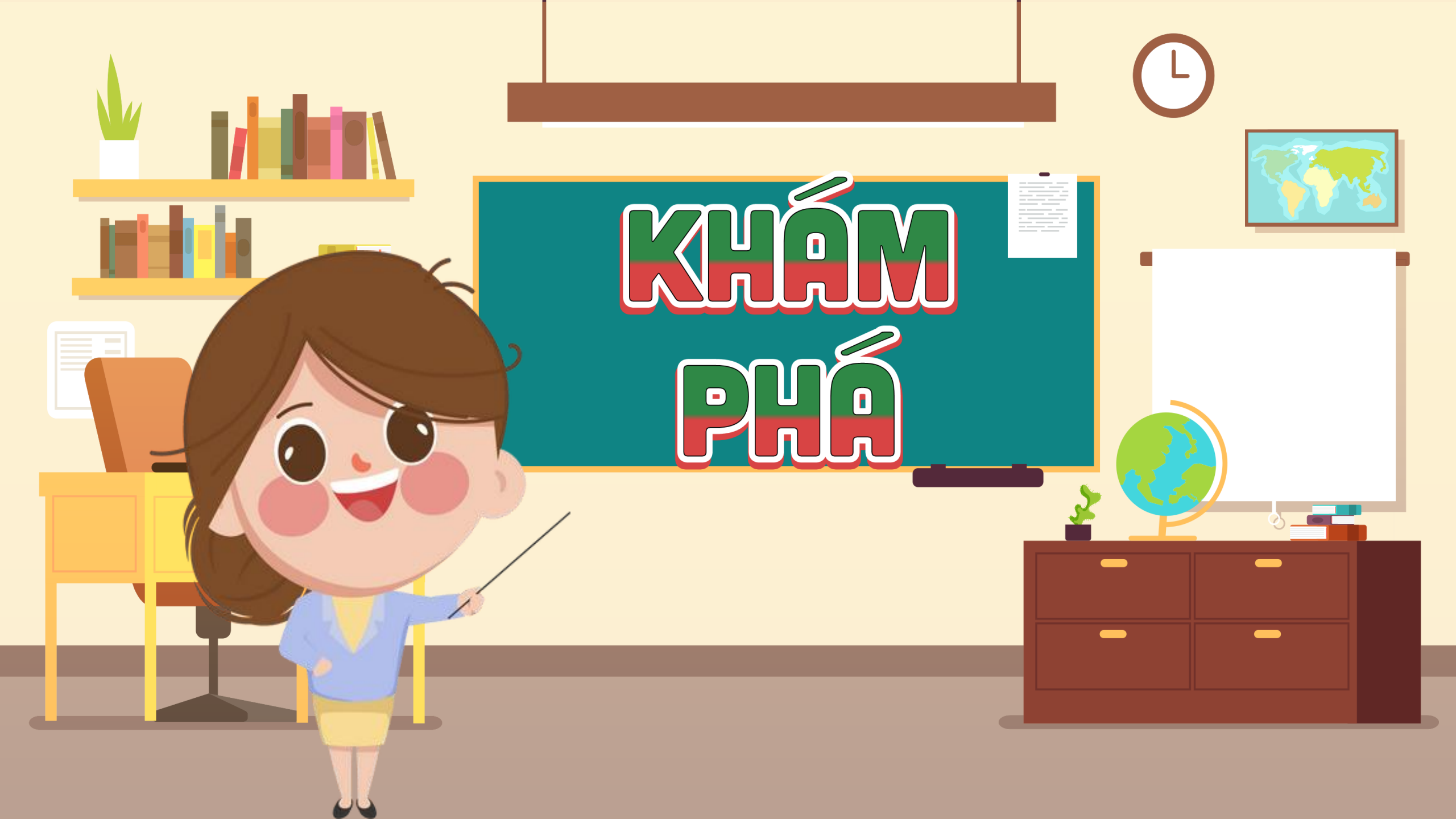

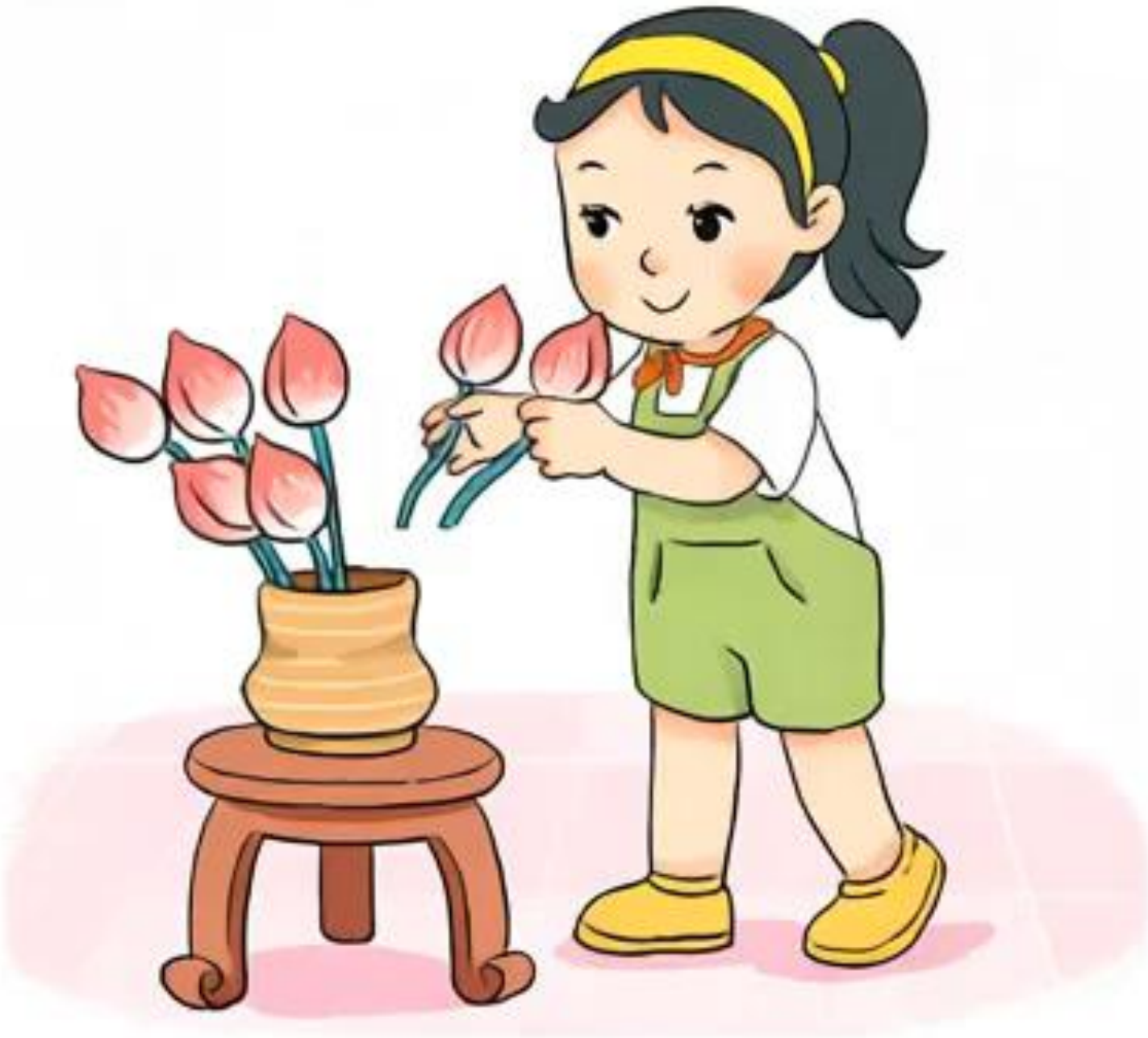

KHÁM
PHÁ

VẬN DỤNG

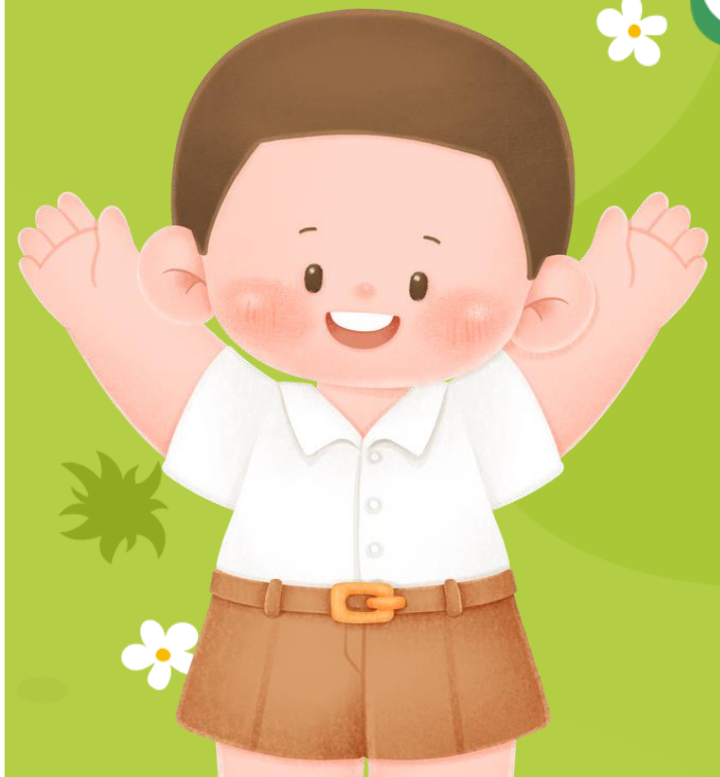

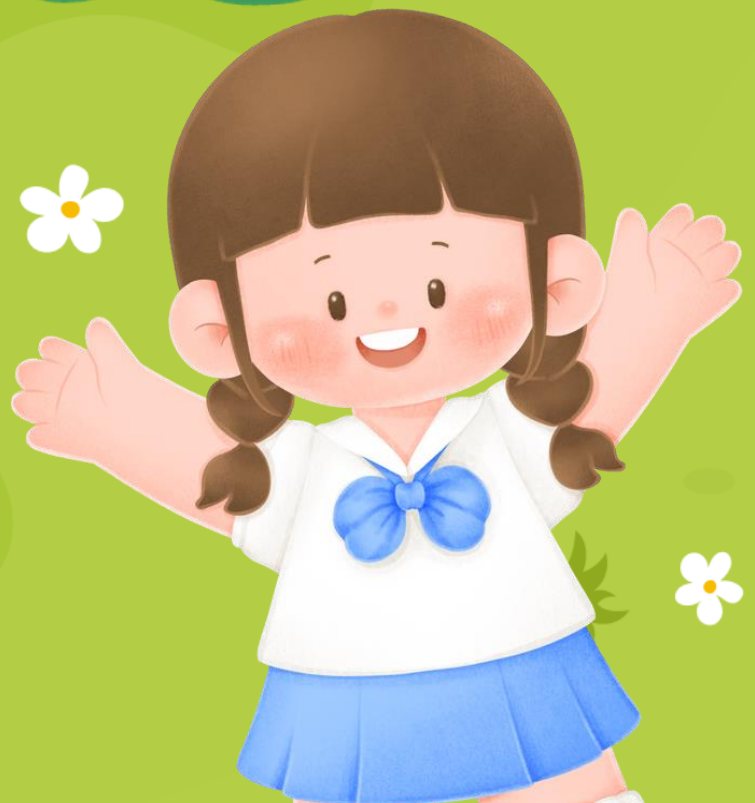

Trò chơi

Cỏ chăm chỉ

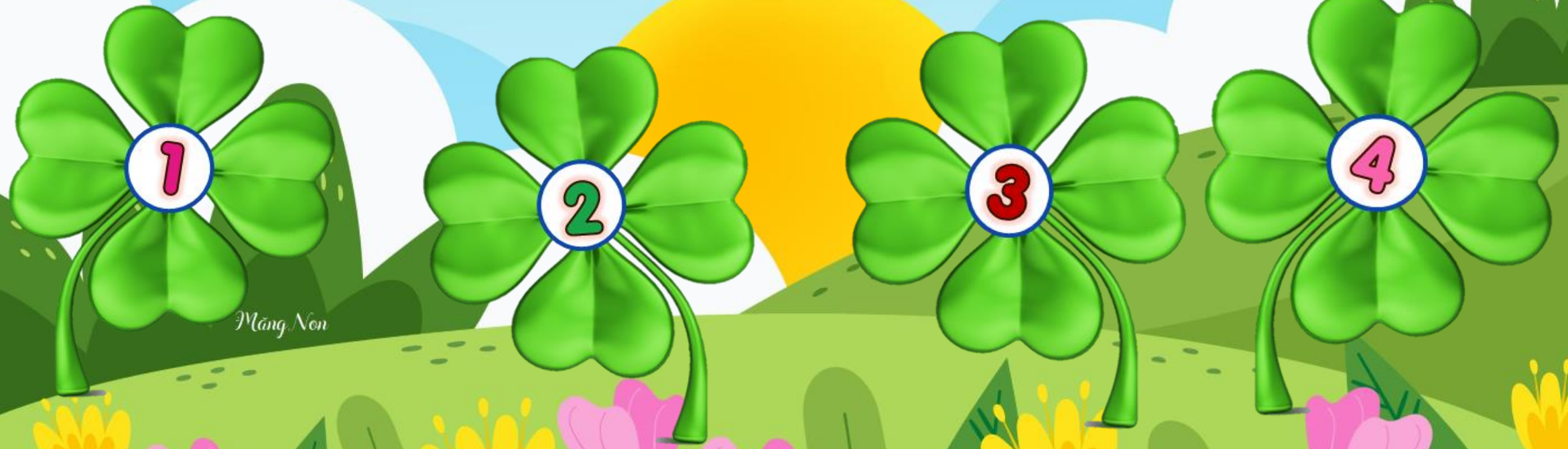

5 + 1 = ?

A 6

B 5

C 7

Măng Non

3 + 2 = ?

A 4

B 5

C 6

7 + 1 = ?

A 7

B 9

C 8

7 + 3 = ?

A 10

B 9

C 8

CHÚC CÁC EM HỌC TỐT!

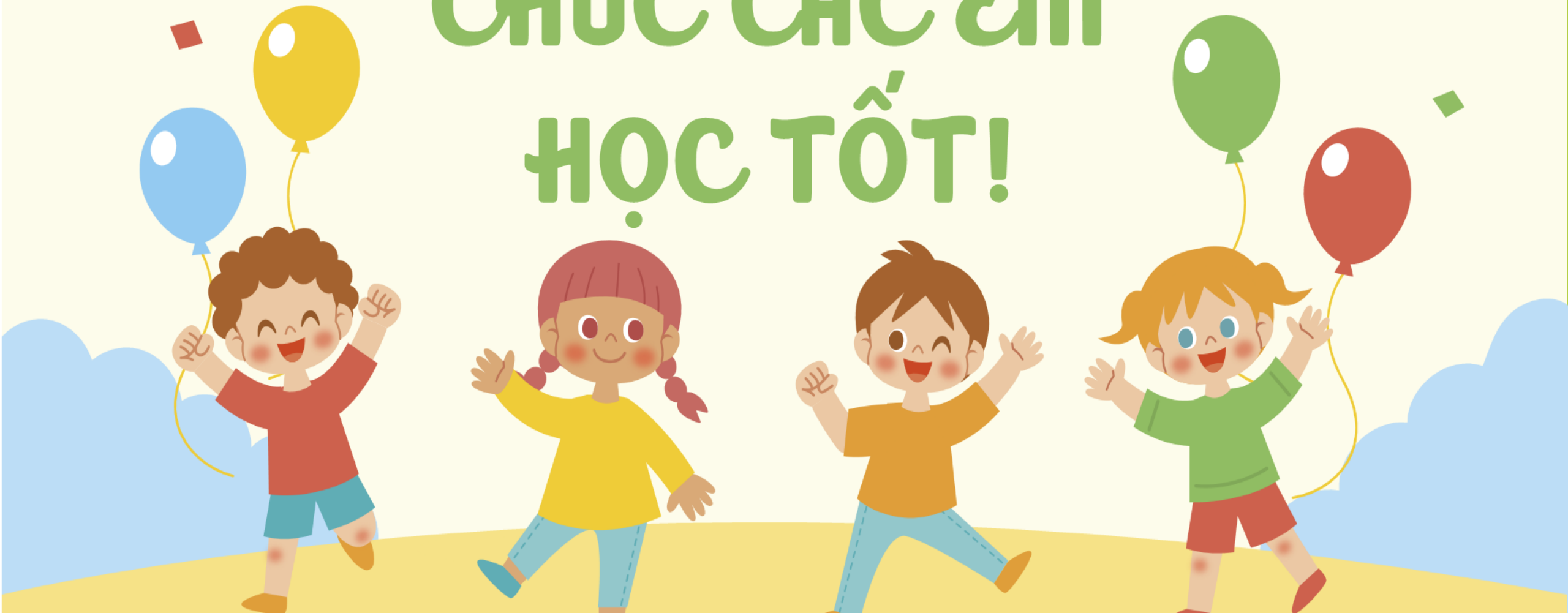